Name _____

Enrichment
13-4

Shady Spots

Each grid stands for one dollar. Darcy shaded designs to show parts of a dollar. How much of each large square is shaded? Write your answer as a money amount, a decimal, and a fraction.

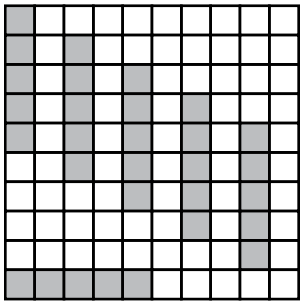

1. _____

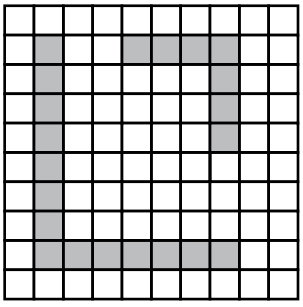

2. _____

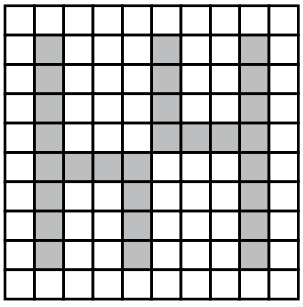

3. _____

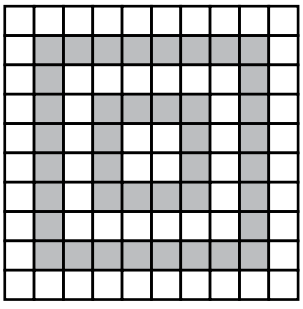

4. _____

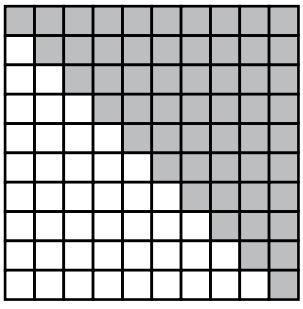

5. _____

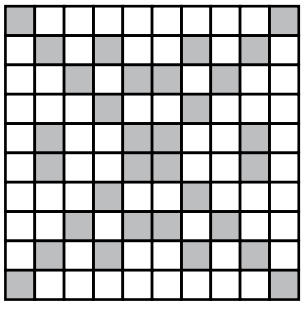

6. _____

Shade a design to show the money amount.

7.

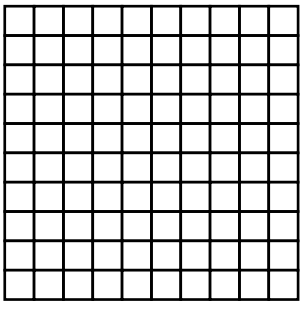

$0.20

8.

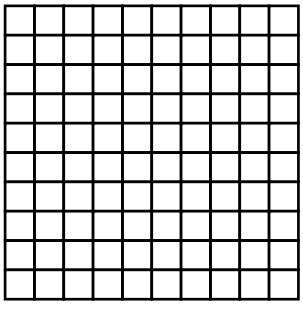

$0.46

Copyright © by Savvas Learning Company LLC. All Rights Reserved.