Name _____

Enrichment
11-3

Multiples or Factors?

Look at the numbers in each box.
Circle if they are multiples or factors, and write the number.

1. Factors of _____
Multiples

6 2
3 1

2. Factors of _____
Multiples

16 40
24 56

3. Factors of _____
Multiples

15 25
40

4. Factors of _____
Multiples

2 4
1

Read the label for each box.
Write at least three numbers in each box that match the description.

5. Multiples of 3

6. Factors of 9

7. Factors of 8

8. Multiples of 7

Copyright © by Savvas Learning Company LLC. All Rights Reserved.